# Count money – pounds

**1** Match the coin or note to its value.

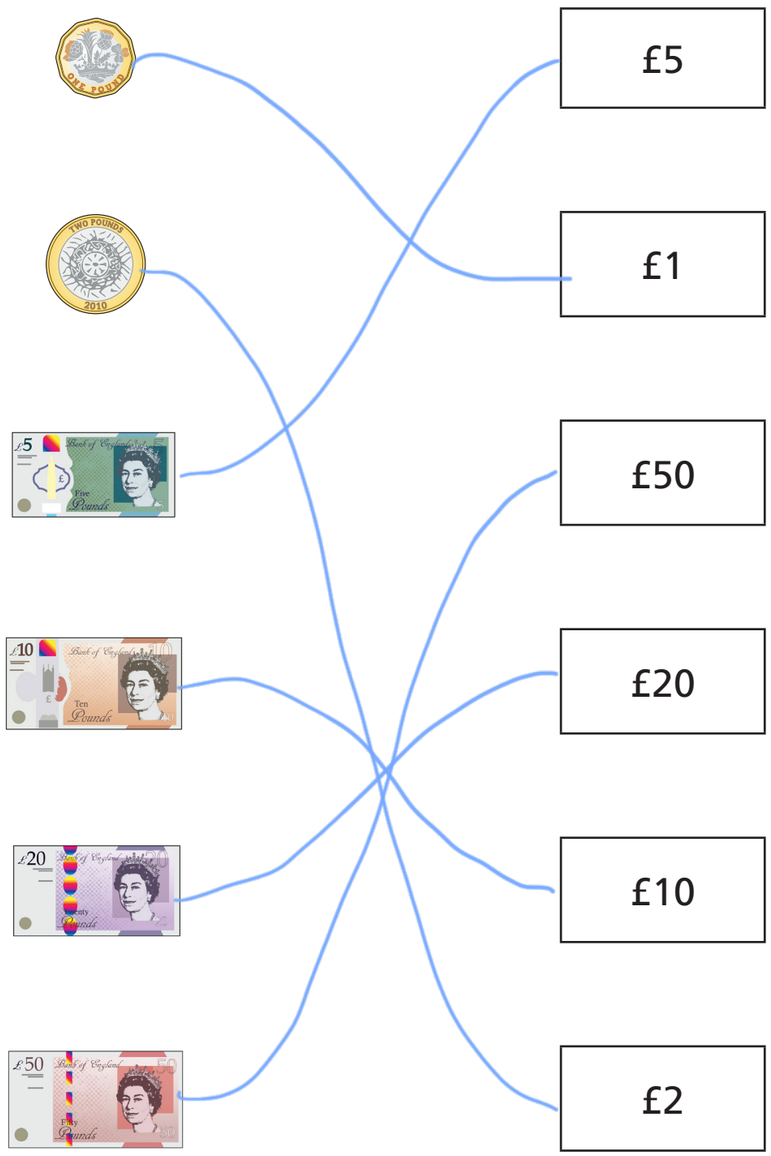


**2** How much money is there?

a) 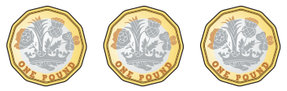 £3

b) 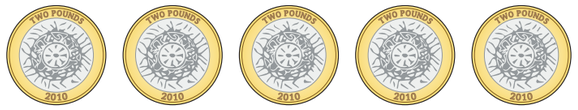 £10

c) 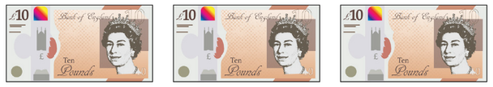 £30

d) 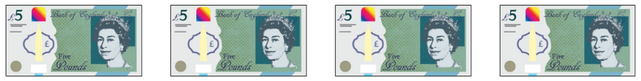 £20

e) 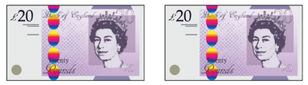 £40

**3** How much money is there?

a) 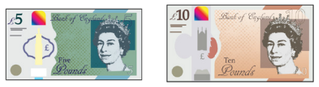 £15

b) 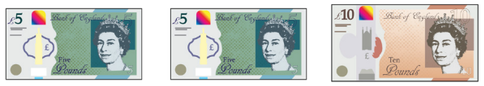 £20

c) 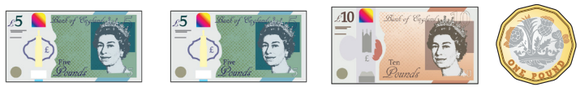 £21

© White Rose Maths 2019

## 4 Complete the bar models.

a)

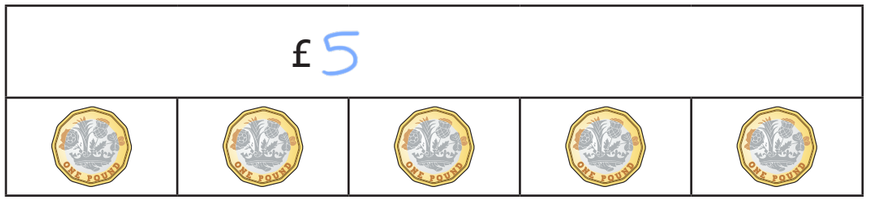


b)

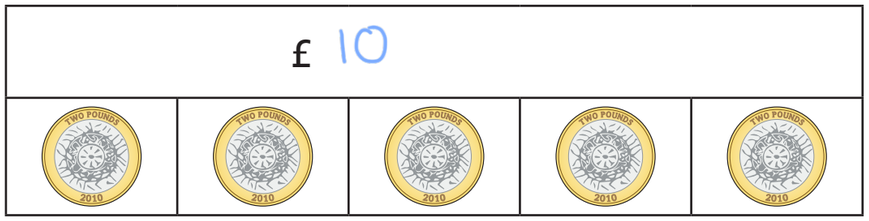


c)

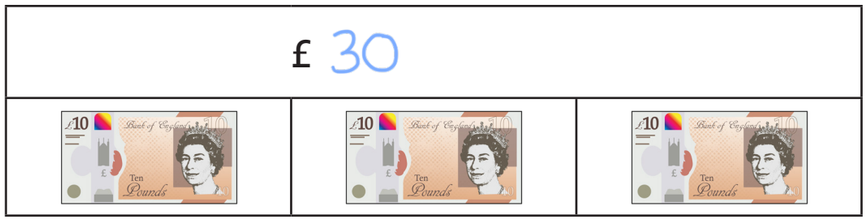


## 5 Write <, > or = to compare the money.

a) 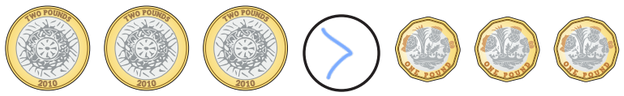

b) 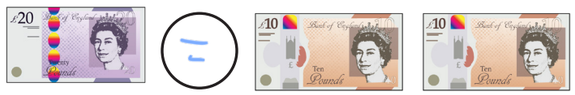

c) 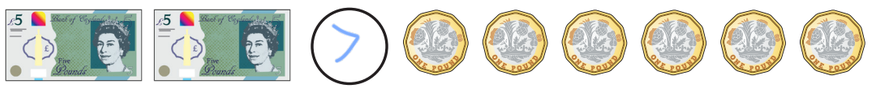

d) 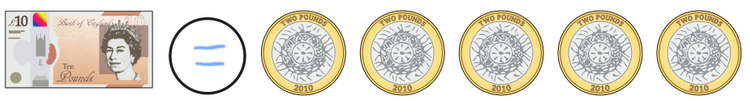

## 6 Dora has this money.

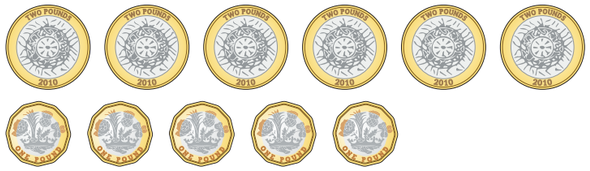

Ron has this money.

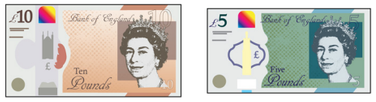

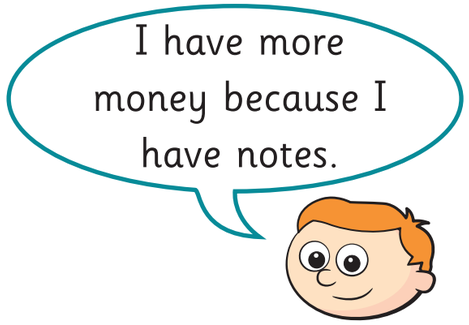


Is Ron correct? No

How do you know?

## 7 Mo has this money.

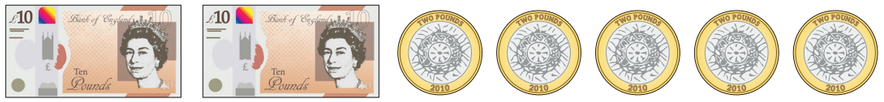

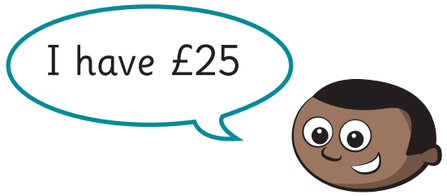


Do you agree with Mo?

Talk about it with a partner.

© White Rose Maths 2019